Activity Sheet: Colour-Breath Analysis

Investigative Question: Is the distribution of red dragon breath type different from the distribution of green dragon breath type?

Number of cards: _____

	Red 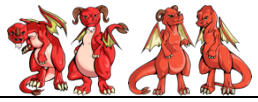	Green 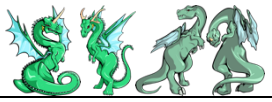
Fire 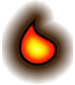		
Ice 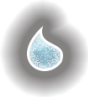		
Acid 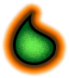		
None 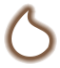		
Total		

Results

There are ___ red dragons with fire breath out of ___ red dragons.

The most common breath type for green dragons is _____.

My sentence: _____

Conclusion

Red dragons have more-or-less the same distribution of breath types as green dragons.

Red dragons have a different distribution of breath types than green dragons.

3 June 2016

Teaching materials provided by Statistics Learning Centre: StatsLC.com.
They can only be used in accordance with the copyright notice at www.StatsLC.com/copyright